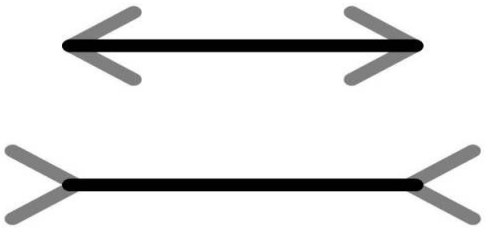

Q. Which line is longer?

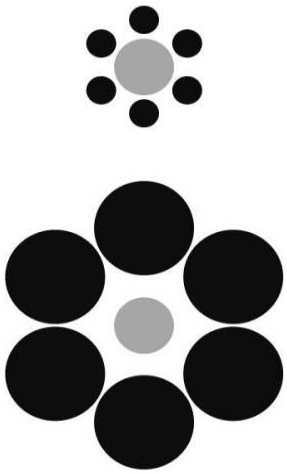

Q. Which gray circle is bigger?

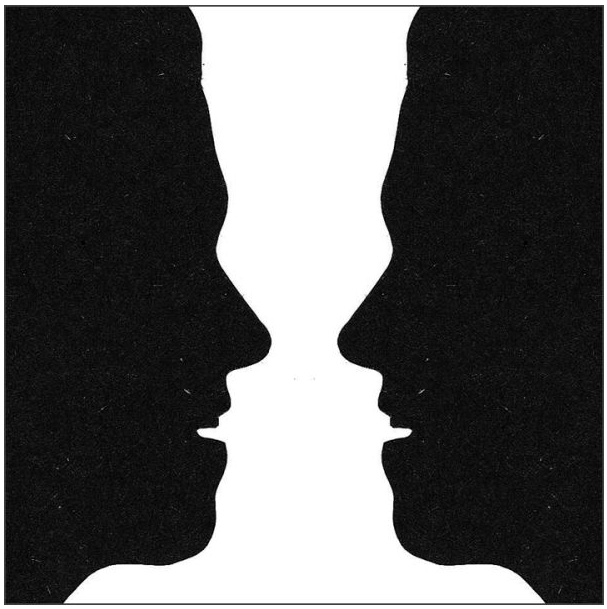

Q: Do you see two people looking at each other or a fancy vase?

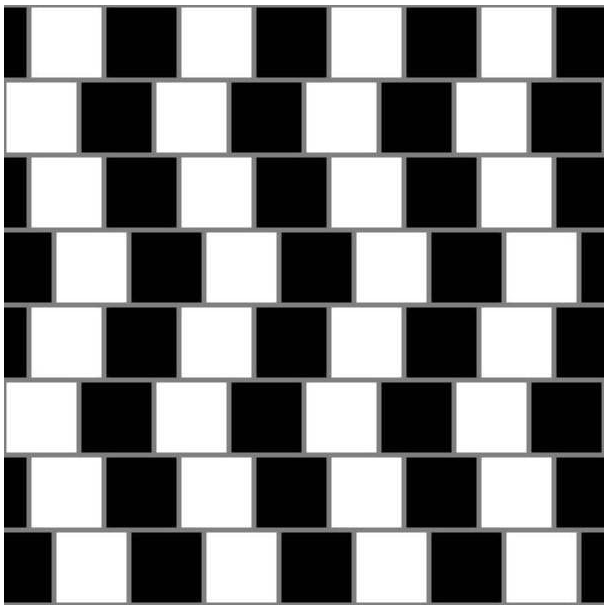

Q. Are the rows even or do they alternately converge?

Answers:

The lines are the same length.

The gray circles are the same size.

The rows are actually even.

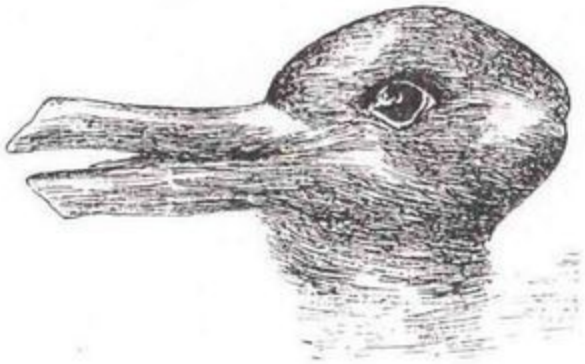

Which animal do you see, a duck or a rabbit?